# INEQUALITIES

| Inequality | Interval Notation | Graph |
|---|---|---|
| $x > 3$ | $(3, \infty)$ | 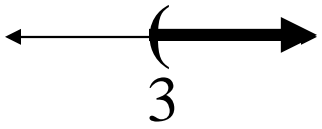  |
| $x \leq 0$ | $(-\infty, 0]$ | 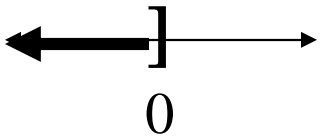  |
| $-2 < x < 6$ | $(-2, 6)$ | 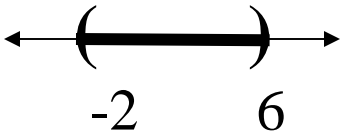  |
| $6 \leq x \leq 7$ | $[6, 7]$ | 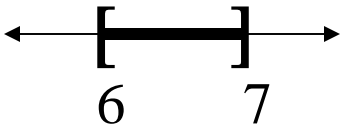  |
| $-10 < x \leq 1$ | $(-10, 1]$ | 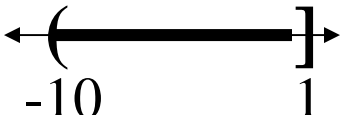  |
| $5 > x \geq 1$ | $[1, 5)$ | 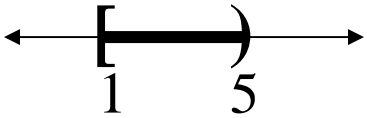  |