MA 15200 Lesson 20 Section 2.1

A relation is any set of ordered pairs. The set of all first components of the ordered pairs is called the **domain**. The set of all second components is called the **range.**

Relations can be represented by tables, sets, equations of two variables, or graphs.

Name	% of all Names
Smith	1.006%
Johnson	0.810%
Williams	0.699%
Brown	0.621%
Jones	0.621%

The table at the left would represent a relation where the ordered pairs are of the form (name, %). An example would be (Williams, 0.699%). The domain would be {Smith, Johnson, Williams, Brown, Jones} and the range is {1.006%, 0.810%, 0.699%, 0.621%}.

<u>Ex 1:</u> Find the domain and range of each relation.

a) $\{(2,-3),(3,-4),(4,-5),(5,-5),(2,-6)\}$

A relation in which each member of the domain corresponds to exactly one member of the range is a **function**. The table above that pairs a last name with a percent of all names is a function because each last name is paired to exactly one percent. Another way to identify a function is the following, it is a **relation in which no two ordered pairs have the same first component and different second components.**

Definition of a Function
A **function** is a correspondence from a first set, called the **domain**, to a second set, called the **range**, such that each element in the domain corresponds to ***exactly one*** element in the range.

If the table was changed as below, the relation is not a function. The percent 0.621% would be paired with both Brown and Jones.

% of all Names	Name
1.006%	Smith
0.810%	Johnson
0.699%	Williams
0.621%	Brown
0.621%	Jones

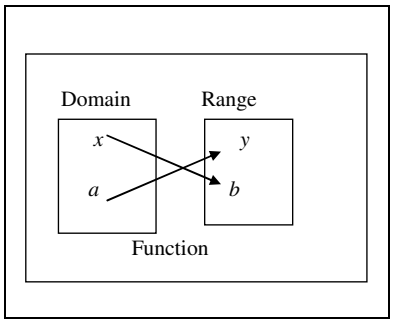

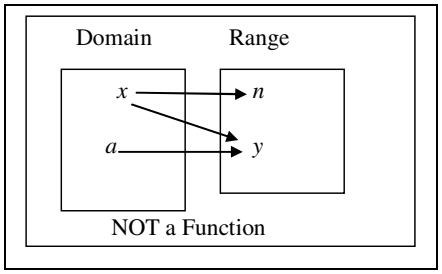

I Determining Whether a Relation is a Function

Ex 2: Determine if each relation is a function.

a)

x	y
0	1
1	0
-1	0
2	-3
-3	-8
-2	-3
4	-15

b) $\{(2,-3),(3,-4),(4,-5),(5,-5),(2,-6)\}$

II Determining Whether an Equation Represents a Function

Many functions are written as equations of two variables. For example, $R=-0.6x+94$, where R represents the average number of meals per person Americans ordered from restaurants and x represents the number of years after 1984. The x is called the **independent variable**, because any number of years after 1984 can be selected. The y is called the **dependent variable,** because its value depends upon the value of x.

Not all equations represent functions. If an equation is solved for y and more than one value of y can be obtained for a given x, then the equation does not define a function.

Ex 3: Determine if each equation is a function or not. Find the domain in interval notation.

a) $y=x^2+2$

c) $x=y^2+2$

b) $y=\sqrt{x-3}$

d) $xy-y=-1$

$e)\quad y = \dfrac{2x}{x-5}$

III Determining if a Graph Represents a Function

Graphs of Functions: A function can be graphed by determining the set of all ordered pairs (points) where x is in the domain and y is in the range. Because each x can only be paired to one y, the **vertical line test** can be used to determine if a graph represents a function. If every possible vertical line would intersect the graph only once, then the graph represents a function.

<u>Ex 2:</u> Determine which graphs are functions.

a)

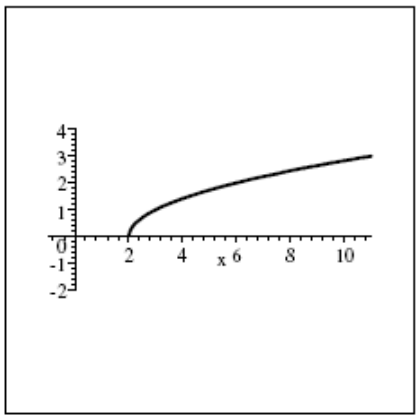

$y = \sqrt{x-2}$

b)

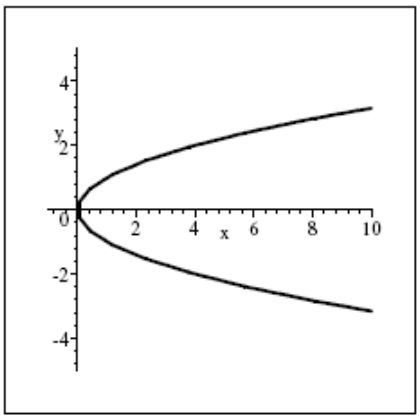

$y^2 = x$

c)

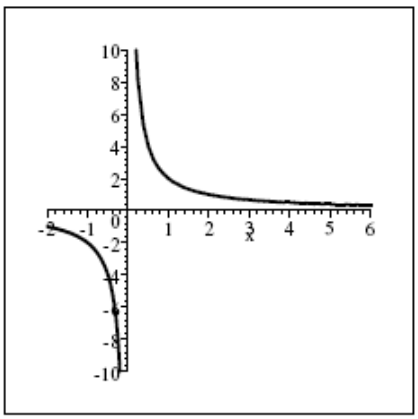

$y = \frac{2}{x}$

d)

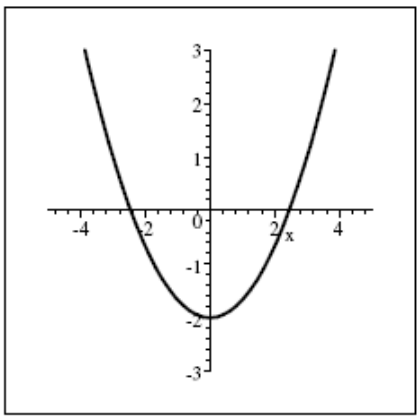

$y = \frac{1}{3}x^2 - 2$

The Vertical Line Test for Functions
If any vertical line intersects a graph in more than one point, the graph does not define y as a function of x.

IV Function Notation

Functions are often named using letters such as *f, g, h, F, G, or p*. The input of the function is x. The output of the function is y, which can be represented as $f(x)$, read f of x or function of x. This notation means the **value of the function at the number *x*** and is known as **function notation.**

The notation $f(2)$ means replace a 2 for the value of x (or the independent variable) in the function. Some substitutions for x do not have to be numbers. *f(x-4)* says to find the **function value** when the original x is replaced with $x - 4$. Remember $f(x)$ means the same thing as y. The function value is the y or *f(x)* value.

<u>Ex 3:</u> If $f(x) = 3x^2 - 2x$ and $g(x) = 4x + 2$, find the following.

$a)$ $f(-1) =$

$b)$ $g(-4) =$

$c)$ $f(a) =$

$d)$ $g(2k) =$

$e)$ $g(m-2) =$

$f)$ $f(n^2+1) =$

$g)$ $g(x+5) =$

V Graphs of Functions

The graph of a function is the graph of its ordered pairs. We have already graphed some equations, but will graph one function here.

Ex 4:

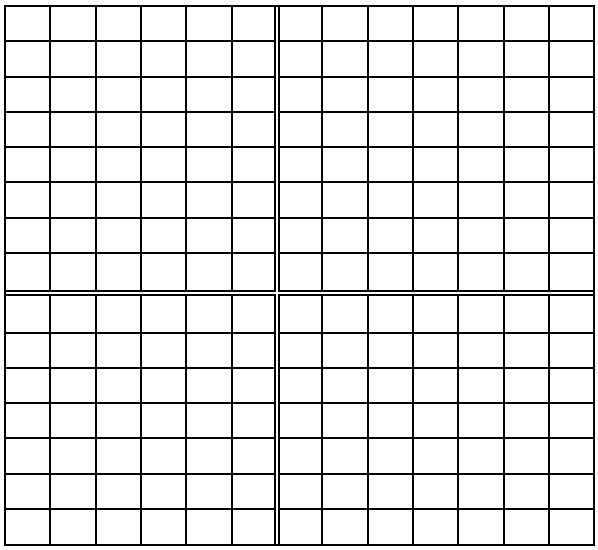

Graph $g(x) = 2x - 3$

The graph above is a line. Any function of the form $f(x) = mx + b$ has a straight line graph and is called a **linear function.**

VI Analyzing the Graph of a Function

Ex 5:

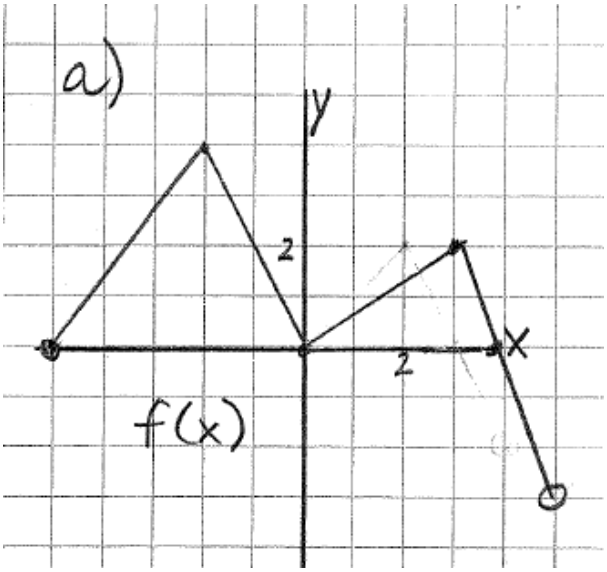

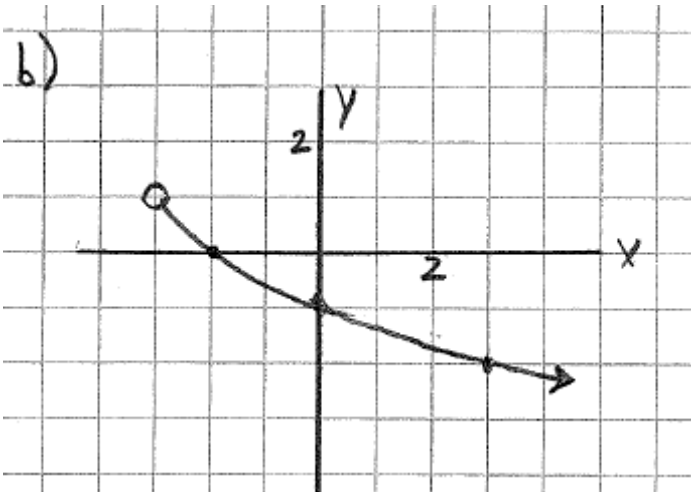

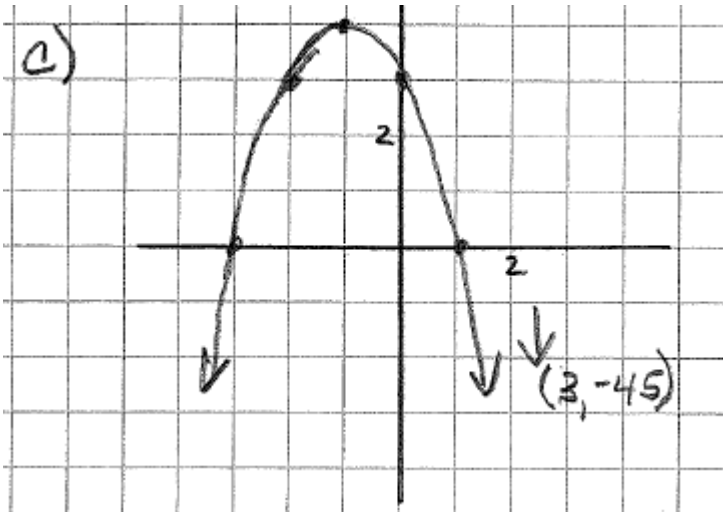

For each graph shown, find the following.

a) The Domain in set-builder notation and interval notation.
b) The Range in set-builder notation and interval notation.
c) $f(3)$
d) For what value of x is $f(x) = 4$?
e) Any x-intercepts
f) Any y-intercept

VII Applied Function Problems

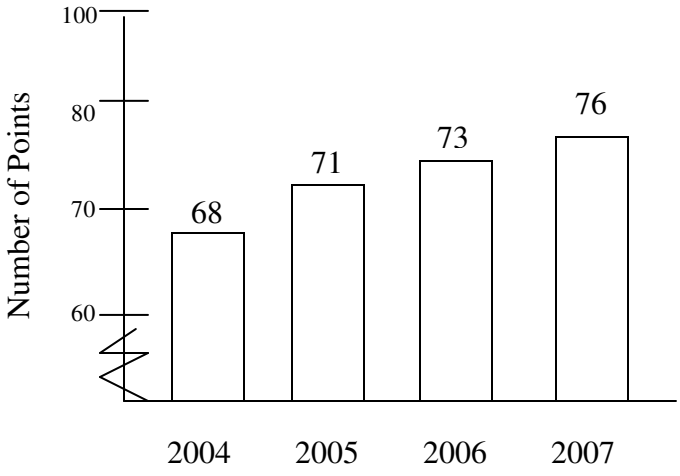

The bar graph below shows the average final exam score for 4 consecutive years.

The functions $f(x) = 3x + 56$ and $g(x) = \frac{2}{5}x^2 + 56$ model the average exam score where x is the number of years after 2000.

<u>Ex 6:</u> a) According to the graph, what was the average exam score in 2007?

b) Using the function *f* model, what was the average exam score in 2007?

c) Does function *f* underestimate or overestimate the actual exam score according to the graph? By how much?

d) Using the function *g* model, what was the average exam score in 2007?

e) Does the function *g* overestimate or underestimate the actual average given in the graph? By how much?