MA 15910 Lesson 3(b) Worksheet

1. Multiply.

$a)$ $(u-5)(3u^2-7u+2)$

$b)$ $(x^2+x-2)(x^2-3x-2)$

2. Use "special product" formulas to find the products.

$a)$ $(5x+4)(5x-4)$

$b)$ $(3x-8)^2$

$c)$ $(4x+3)^2$

3. Write each as a polynomial.

$a)\quad (4-a)^3$

$b)\quad (c+5)^2(c-5)^2$

$c)\quad (2g-1)^4$

4.

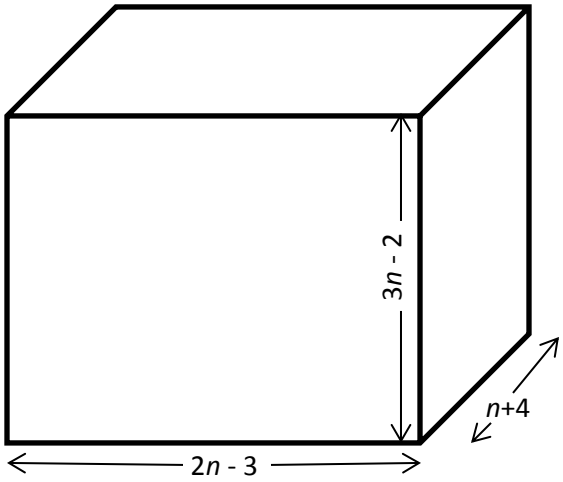

Write a polynomial that represents the volume of this rectangular box.

5. Write a polynomial for volume of the rectangular box shown above in problem 4, if the length and width are both increased by 2 and the height is decreased by 3.

Find the area of the shaded region in each problem.

6.

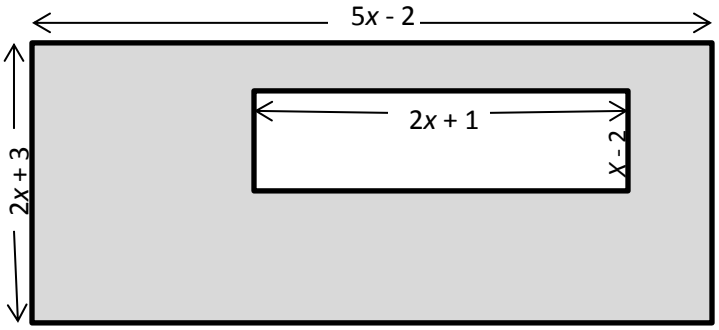

7.

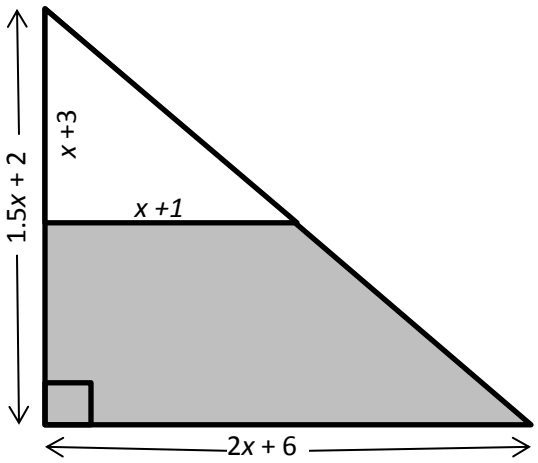

8.

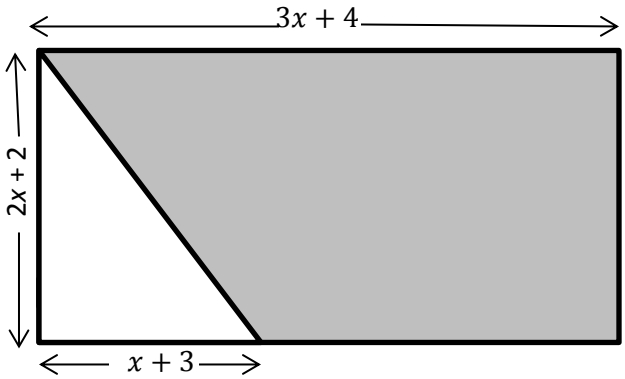