MA 16020 LESSON 11: AREA BETWEEN TWO CURVES (ALGEBRA REVIEW)

Common Graphs:

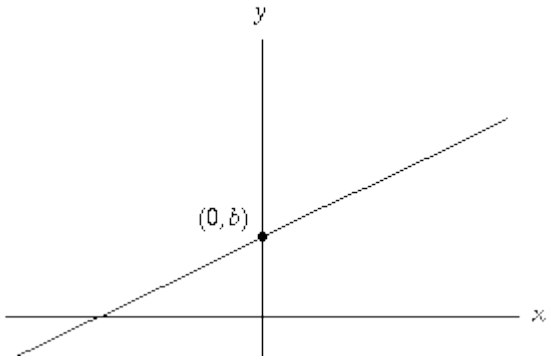

$y = mx + b$

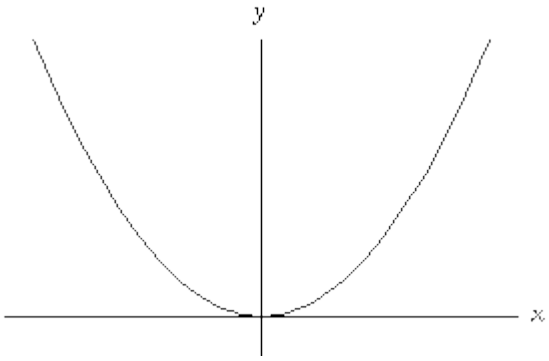

$y = x^2$

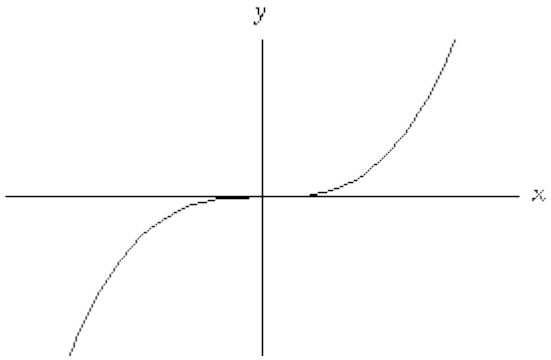

$y = x^3$

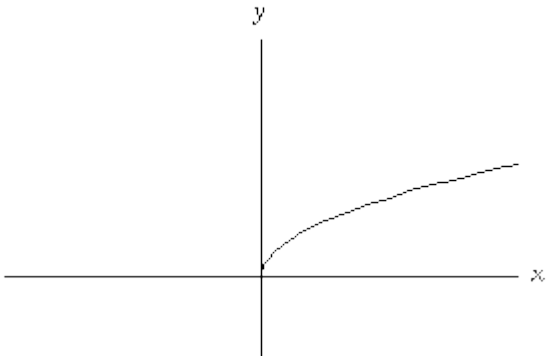

$y = \sqrt{\mathrm{x}}$

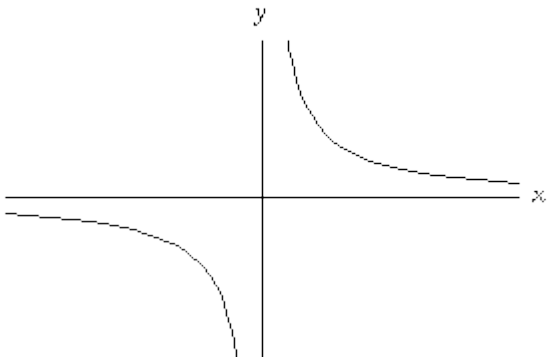

$y = \frac{1}{\mathrm{x}}$

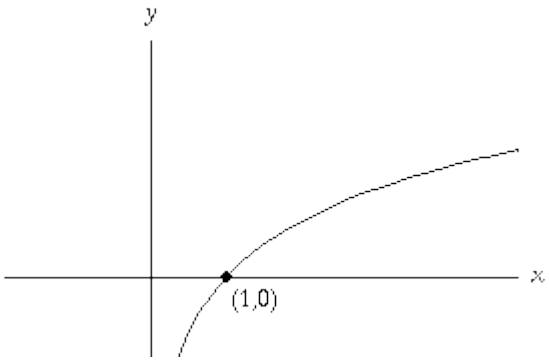

$y = \ln(x)$

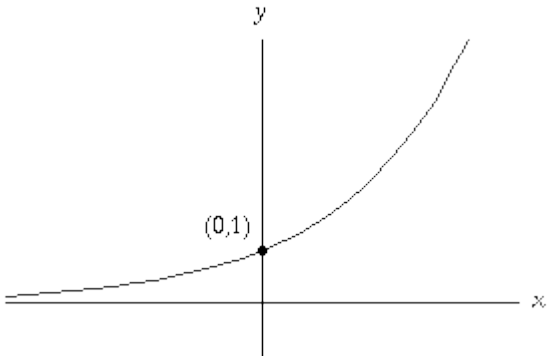

$y = e^{x}$

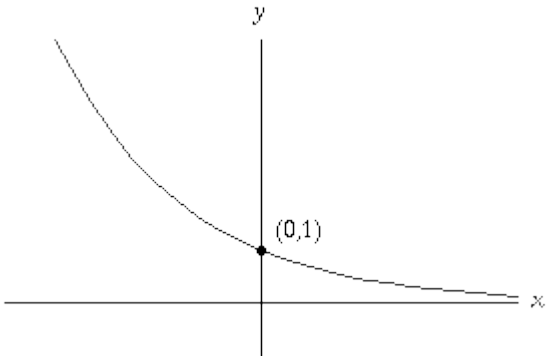

$y = e^{-x}$

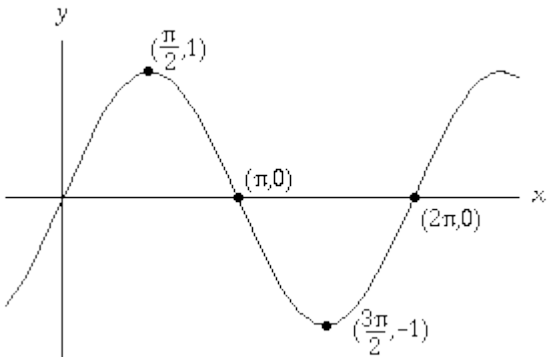

$y = \sin(x)$

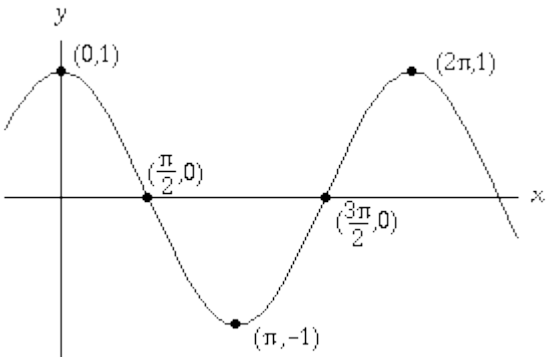

$y = cos(x)$

<u>(OPTIONAL HOMEWORK):</u> Graph the following functions

1. $y = -\frac{2}{5}x + 3$
2. $y = 2x^2 + 1$
3. $y = -x^2 + 7$
4. $y = \sqrt{x + 3}$
5. $y = \frac{x}{12}$
6. $y = e^{2t}$
7. $y = e^{5t}$
8. $y = \cos(x) + 3$
9. $y = -\sin(x)$
10. $y = x^2 + 2x + 1$

* Note for 10. Rewrite y using the Perfect Square Formula.